Learning Objective: To find the volume of shapes by counting cubes

If the volume of each square is 1 cm^3, find the volume for the shapes shown below.

1 = 1 cm^3

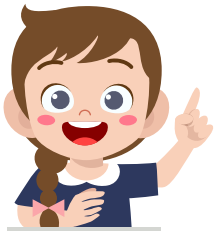

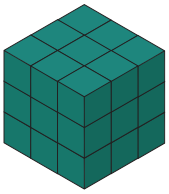

Volume = _____ cm^3

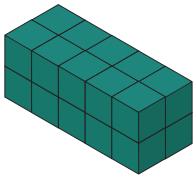

Volume = _____ cm^3

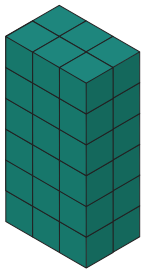

Volume = _____ cm^3

Complete the questions below.

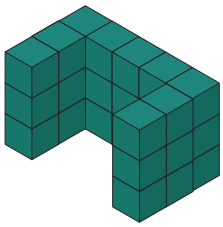

Find the volume of each shape by working out the number of cubes. The volume of each cube is 1 cm^3.

Volume = _____ cm^3

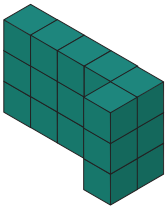

Find the volume of each shape by working out the number of cubes. The volume of each cube is 1 cm^3.

Volume = _____ cm^3

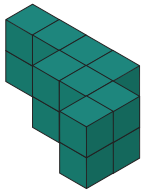

Find the volume of each shape by working out the number of cubes. The volume of each cube is 1 cm^3.

Volume = _____ cm^3

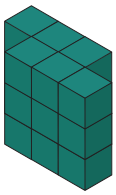

Find the volume of each shape by working out the number of cubes. The volume of each cube is 1 cm^3.

Volume = _____ cm^3

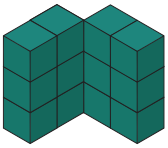

Find the volume of each shape by working out the number of cubes. The volume of each cube is 1 cm^3.

Volume = _____ cm^3

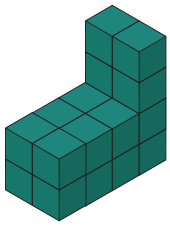

Find the volume of each shape by working out the number of cubes. The volume of each cube is 1 cm^3.

Volume = _____ cm^3

MATHEMATICS: ANSWER SHEET

if you need additional help please contact us at 1300 182 000 or visit our website clueylearning.com.au

Learning Objective: To find the volume of shapes by counting cubes

If the volume of each square is 1 cm³, find the volume for the shapes shown below.

1 = 1 cm³

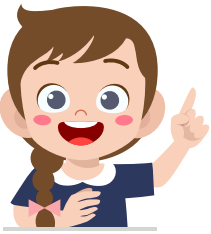

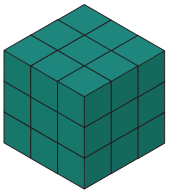

Volume = 27 cm³

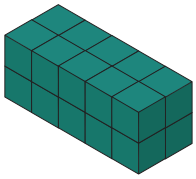

Volume = 20 cm³

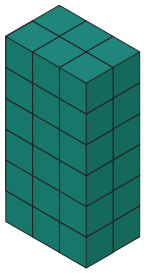

Volume = 36 cm³

Complete the questions below.

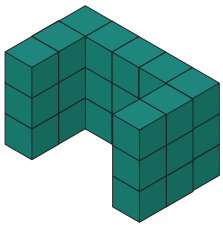

Find the volume of each shape by working out the number of cubes. The volume of each cube is 1 cm³.

Volume = 27 cm³

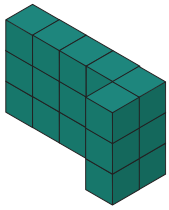

Find the volume of each shape by working out the number of cubes. The volume of each cube is 1 cm³.

Volume = 18 cm³

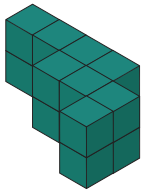

Find the volume of each shape by working out the number of cubes. The volume of each cube is 1 cm³.

Volume = 16 cm³

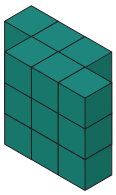

Find the volume of each shape by working out the number of cubes. The volume of each cube is 1 cm³.

Volume = 18 cm³

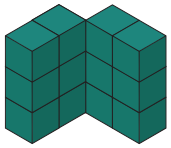

Find the volume of each shape by working out the number of cubes. The volume of each cube is 1 cm³.

Volume = 12 cm³

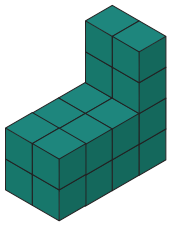

Find the volume of each shape by working out the number of cubes. The volume of each cube is 1 cm³.

Volume = 20 cm³