MATHEMATICS: PLACE VALUE

Learning Objective: To recognise, write and order numbers up to four digits

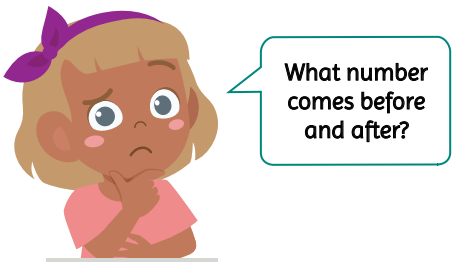

Circle the value of the numbers in bold.

8109	hundreds	tens	thousands	ones
2**9**87	ones	tens	hundreds	thousands
812**2**	hundreds	ones	thousands	tens
3**4**26	thousands	hundreds	tens	ones
69**1**6	tens	thousands	hundreds	ones

Circle the value of the number in bold.

154**7**	
thousands	hundreds
tens	ones

Circle the value of the number in bold.

4210	
thousands	hundreds
tens	ones

Complete the questions below.

Complete the table.

Before		After
4108	4109	
	450	451

Complete the table.

Before		After
998	999	
	1900	1901

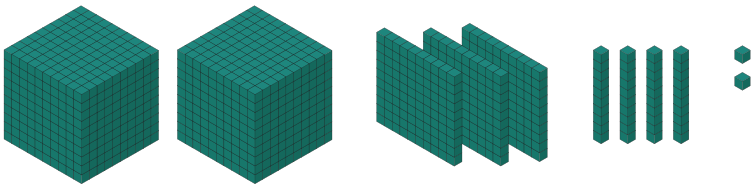

Circle the number that comes after the number represented by the Base 10 materials.

2341	2353	2343

MATHEMATICS: ANSWER SHEET

Learning Objective: To recognise, write and order numbers up to four digits

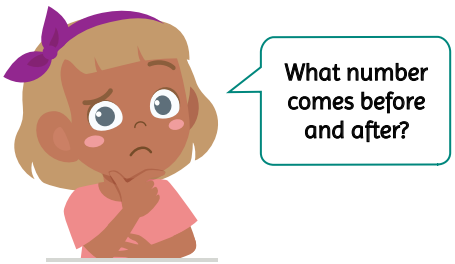

Circle the value of the numbers in bold.

8109	hundreds	tens	(thousands)	ones
2**9**87	ones	tens	(hundreds)	thousands
812**2**	hundreds	(ones)	thousands	tens
3**4**26	thousands	(hundreds)	tens	ones
6**9**16	(tens)	thousands	hundreds	ones

Complete the questions below.

Complete the table.

Before		After
4108	4109	4110
449	450	451

Complete the table.

Before		After
998	999	1000
1899	1900	1901

Circle the value of the number in bold.

1547

thousands	hundreds
tens	(ones)

Circle the value of the number in bold.

4210

(thousands)	hundreds
tens	ones

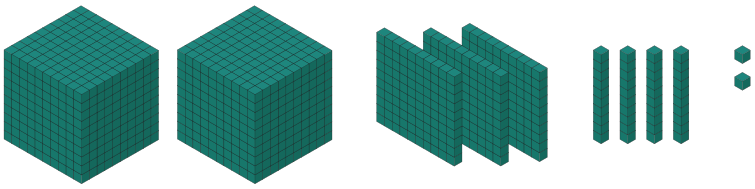

Circle the number that comes after the number represented by the Base 10 materials.

2341 | 2353 | (2343)