Learning Objective: To recognise, write and order numbers up to four digits

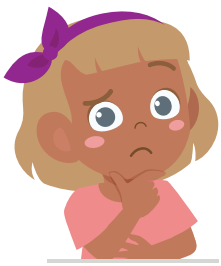

Circle the value of the numbers in bold.

4**5**01	hundreds	tens	thousands	ones
73**5**2	ones	tens	hundreds	thousands
396**2**	hundreds	ones	thousands	tens
53**7**1	thousands	hundreds	tens	ones
9755	tens	thousands	hundreds	ones

Complete the questions below.

Complete the table.

Before		After
5602	5603	
	240	241

Circle the value of the number in bold.

3**7**59	
thousands	hundreds
tens	ones

Complete the table.

Before		After
698	699	
	2800	2801

Circle the value of the number in bold.

8210	
thousands	hundreds
tens	ones

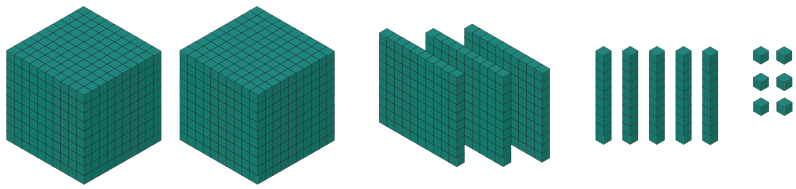

Highlight the number that comes after the number represented by the Base 10 materials.

2357	2356	2346

MATHEMATICS: ANSWER SHEET

Learning Objective: To recognise, write and order numbers up to four digits

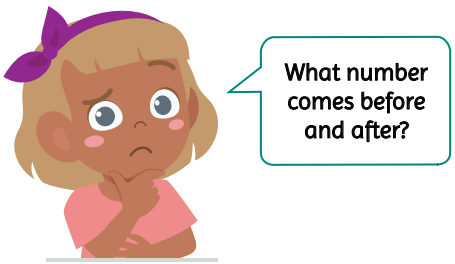

Circle the value of the numbers in bold.

4**5**01	(hundreds)	tens	thousands	ones
73**5**2	ones	(tens)	hundreds	thousands
396**2**	hundreds	(ones)	thousands	tens
53**7**1	thousands	hundreds	(tens)	ones
9755	tens	(thousands)	hundreds	ones

Circle the value of the number in bold.

3**7**59	
thousands	(hundreds)
tens	ones

Circle the value of the number in bold.

8**2**10	
(thousands)	hundreds
tens	ones

Complete the questions below.

Complete the table.

Before		After
5602	5603	5604
239	240	241

Complete the table.

Before		After
698	699	700
2799	2800	2801

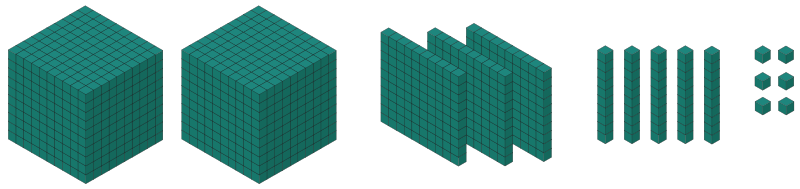

Highlight the number that comes after the number represented by the Base 10 materials.

2357	(2356)	2346